U5L6 wkst answers

April-20-15 10:51 AM

start up

U5L6 (A)

7.4 EXERCISES

A 1. Determine each value of x. Point O is the centre of each circle.

a)

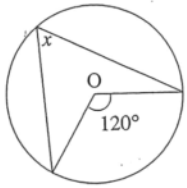

b)

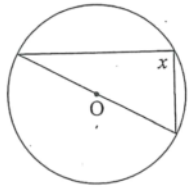

c)

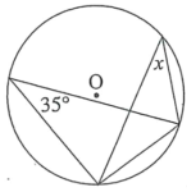

d)

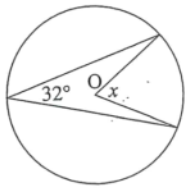

e)

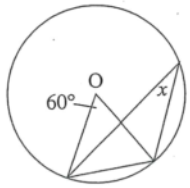

f)

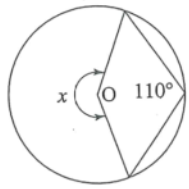

2. Determine each value of x and y. Point O is the centre of the circle.

a)

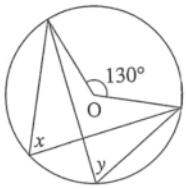

b)

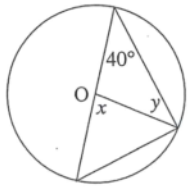

c)

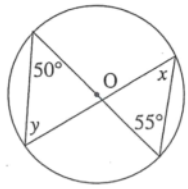

d)

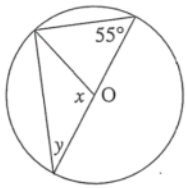

e)

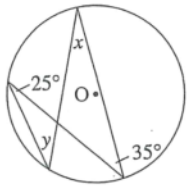

f)

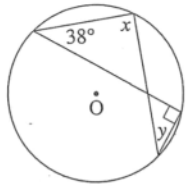

U5L6 (B) Assignment

EXERCISE 5D

1

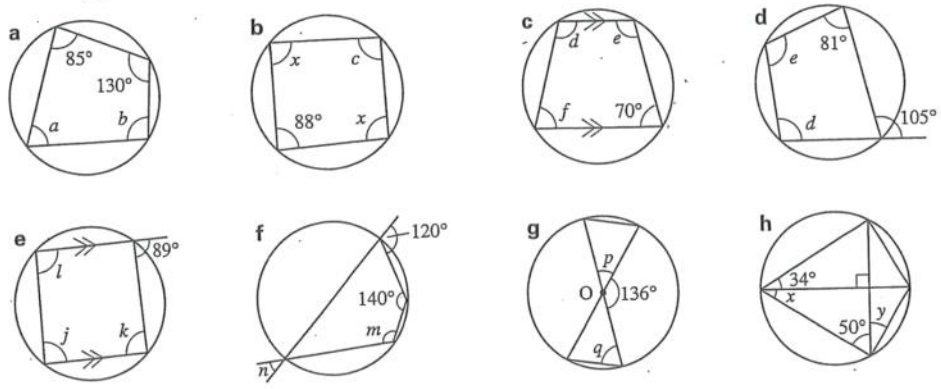

Find the size of the lettered angles in each of these circles.

2

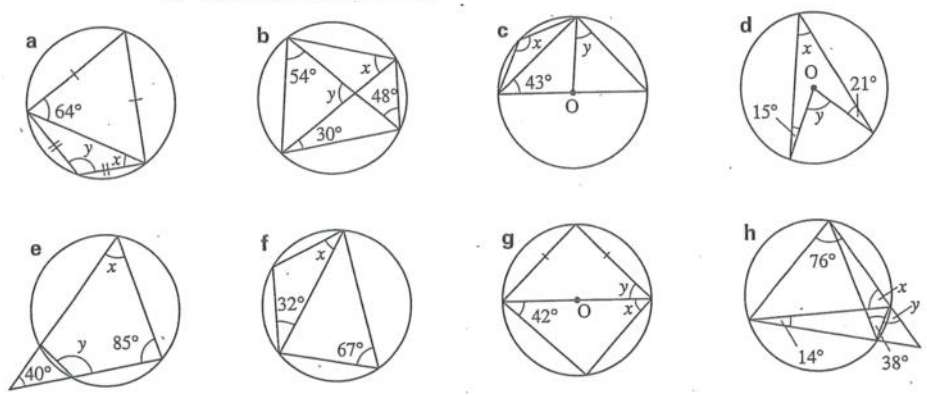

Find the values of x and y in each of these circles. O is the centre.

3

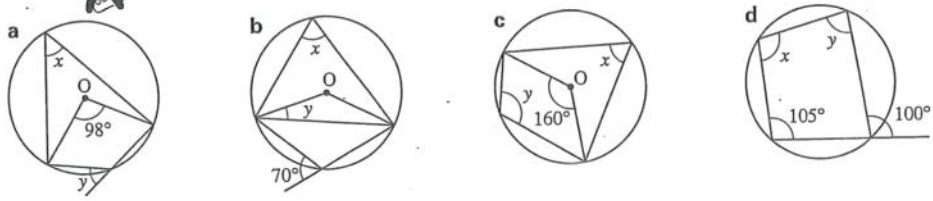

Find the values of x and y in each of these circles, centre O.

4

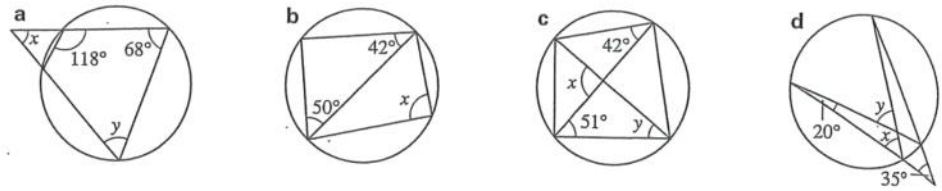

Find the values of x and y in each of these circles.

5

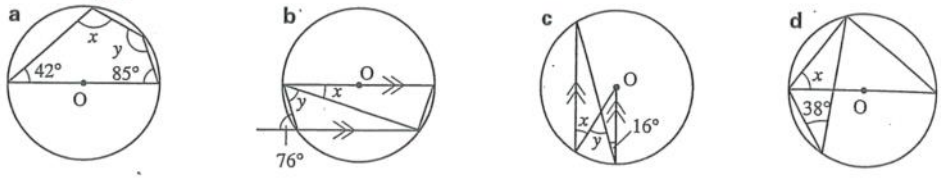

Find the values of x and y in each of these circles, centre O.

JAM **6** The cyclic quadrilateral PQRT has ∠ROQ equal to 38°. POT is a diameter of a circle, centre O and parallel to QR. Calculate

a ∠ROT **b** ∠QRT

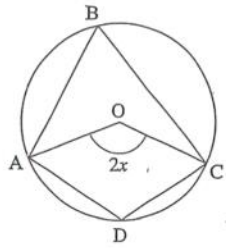

PROOF **7** ABCD is a cyclic quadrilateral within a circle centre O. Angle AOC is $x°$.

a Write down the value of the angle ABC.

b Write down the value of the **reflex** angle AOC.

c Prove that the sum of a pair of opposite angles of a cyclic quadrilateral is 180°.